Name _____ Score _____

Chapter Test 11 on Antarctica, Oceania, and New Zealand

Part 1 - Multiple Choice (21 pts.) Read the following statements carefully. Select and circle the **most correct** choice from among the choice provided.

1. Among the island groups, another name that means **black islands** is:
   A. Amnesia
   B. Melanesia
   C. Micronesia
   D. Polynesia

2. Among the island groups, another name that means **many islands** is:
   A. Amnesia
   B. Melanesia
   C. Micronesia
   D. Polynesia

3. Among the island groups, another name that means **small islands** is:
   A. Amnesia
   B. Melanesia
   C. Micronesia
   D. Polynesia

4. Which is **not** an independent country?
   A. French Polynesia
   B. Kiribati
   C. Papua New Guinea
   D. Tonga

5. A group of islands is known as a/an:
   A. archipelago
   B. atoll
   C. lagoon
   D. peninsula

6. An island formed by the remains of sea animals in the Pacific is known as a/an:
   A. archipelago
   B. atoll
   C. lagoon
   D. peninsula

TURN THE PAGE!

Penns Valley Publishers ©2007

7. **Most** New Zealanders are from what ethnic group?
   A. Aboriginal
   B. Asian
   C. European
   D. Maori

8. What is the population of New Zealand?
   A. 2 million
   B. 4 million
   C. 10 million
   D. 40 million

9. Much of New Zealand's energy needs are produced by:
   A. coal
   B. oil
   C. natural gas
   D. hydroelectricity

10. Which one of the following is **not** a **major product** of New Zealand?
    A. butter
    B. kiwi fruit
    C. chicken
    D. wool

11. Which one is **not** a **major secondary** industry of New Zealand?
    A. food processing
    B. steel products
    C. textile products
    D. wood products

12. How much of Antarctica is covered by ice?
    A. 50%
    B. 75%
    C. 85%
    D. 98%

13. Which statement is **most true** about Antarctica?
    A. It is a polar desert.
    B. It has a warm season.
    C. Summers occur during June, July, and August.
    D. It has no volcanoes.

14. How much of the world's fresh water supply is stored on Antarctica?
    A. 50%
    B. 70%
    C. 80%
    D. 90%

TURN THE PAGE!

Penns Valley Publishers ©2007

15. What mammal is found on Antarctica?
    A. seals
    B. penguins
    C. whale
    D. There is no mammal found on Antarctica.

16. Which word does **not** describe Antarctica?
    A. coldest
    B. driest
    C. lowest
    D. windiest

17. Which geographic feature is **not** a part of Antarctica?
    A. deserts
    B. forests
    C. mountains
    D. volcanoes

18. What are the two **main** economic activities of Antarctica?
    A. mining and fishing
    B. tourism and mining
    C. fishing and tourism
    D. fur trading and fishing

19. What phrase **best** describes New Zealand's climate?
    A. dry, polar climate
    B. continental climate
    C. tropical climate
    D. temperate, marine climate

20. How many people are permanent residents of Antarctica?
    A. 0
    B. 1,000
    C. 5,0000
    D. 10,000

21. Which one of the following is a **major** product of New Zealand?
    A. leather
    B. rice
    C. wheat
    D. wool

TURN THE PAGE!

Part 2

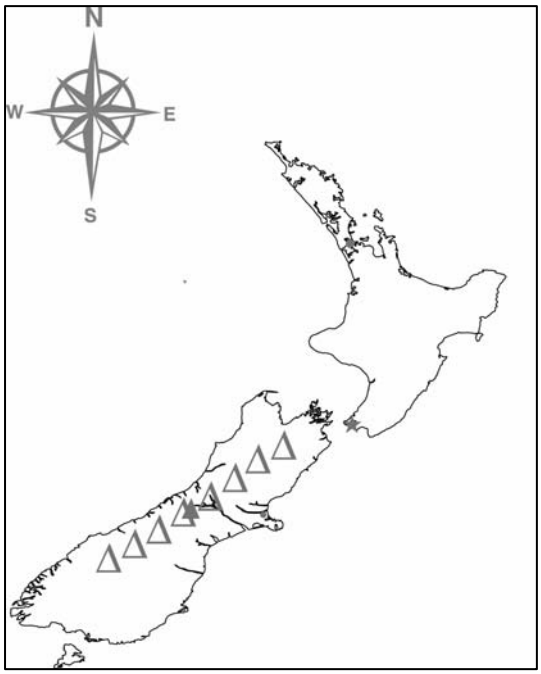

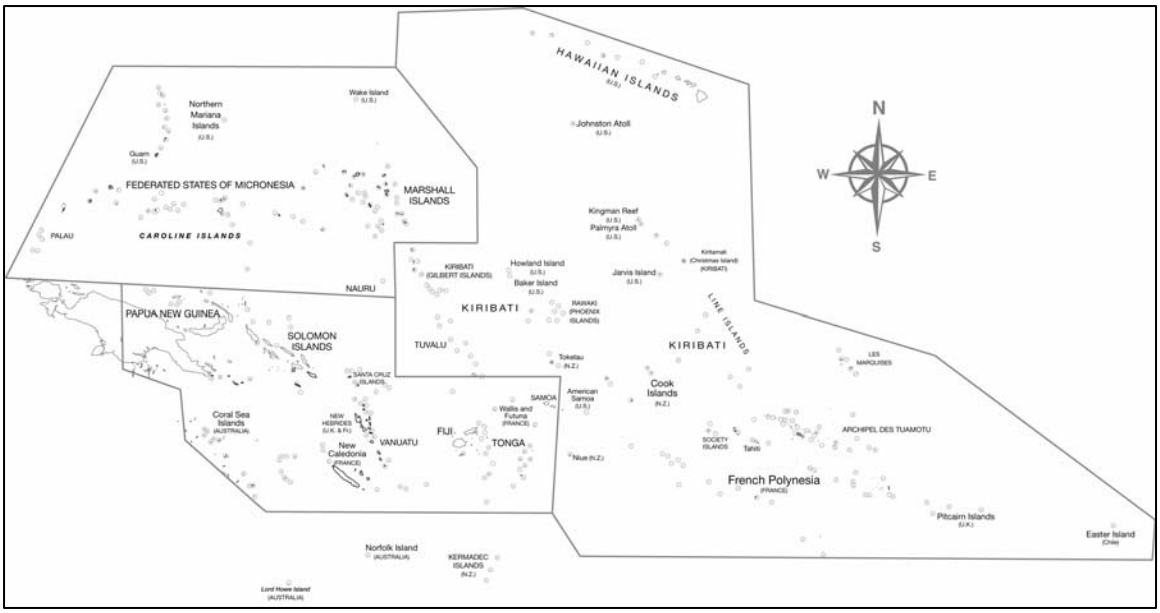

- Labeling (11pts.) Check off each item as you complete the map of Oceania on the this page. Place a check mark by each item after you label it.

1. label the islands of ___Micronesia, ___Melanesia, and ___Polynesia
2. label the following:

___	a. New Zealand	___	e. Cook Strait
___	b. South Island	___	f. Southern Alps
___	c. North Island	___	g. Tasman Sea
___	d. Wellington	___	h. Mount Cook

TURN THE PAGE!

Part 3 - Labeling (12 pts.) Label the map of Antarctica on the **next page**. Using the words in the Word Box, write them in their correct location. Cross off each word after you have used it.

Word Box

Atlantic Ocean	Antarctic Circle	Antarctic Peninsula	Argentina
Australia	Indian Ocean	Mt. Erebus	Pacific Ocean
Transantarctic Mountains	South Geographic Pole	South Magnetic Pole	Vinson Massif

Part 4

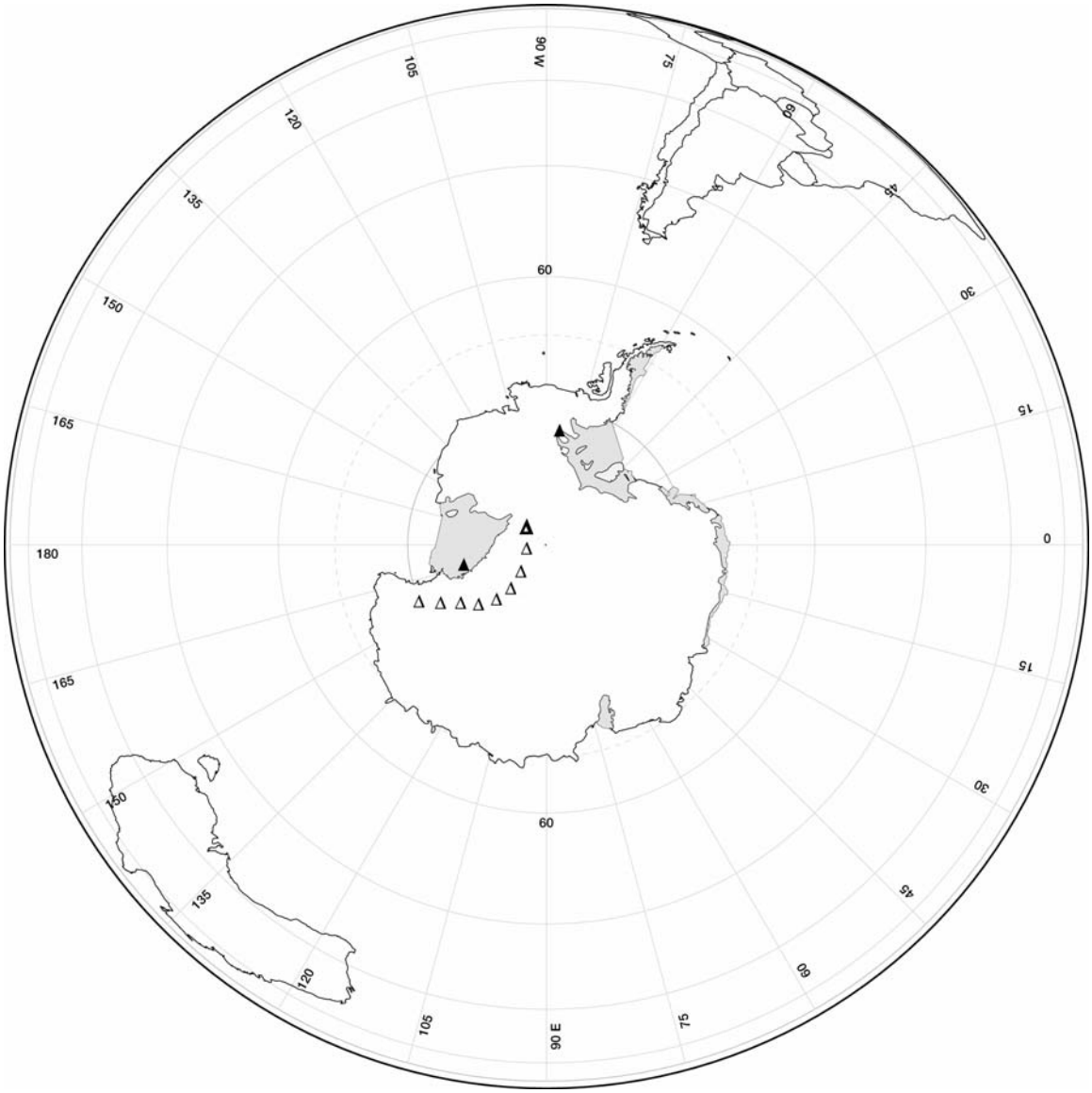

- Fill-in-the-blanks (8 pts.) Use words from the word box to fill in the blanks with the most correct answer for each question. **Four choices in the word box will not be used.** Note: Cross off words in the word box that you have used.

Word Box

Australia	Aboriginals	Christianity	Fiji	Great Britain
Maoris	Islam	Nauru	New Zealand	Papua New Guinea
Pacific Islanders	Southeast Asia			

1. Which is one of the **least** populated countries in Oceania? _____
2. Which country has the **greatest** population in Oceania? _____
3. What European country colonized **much** of Oceania? _____
4. Who were the **first** people to settle New Zealand? _____
5. Who were the **first** people to settle Australia? _____
6. Which country was **first** settled by Polynesians? _____
7. From what region did many of the **first** settlers come to settle the Pacific Islands? _____
8. Which religion has the **greatest** number of followers in Oceania? _____

TURN THE PAGE!

TURN THE PAGE!

Part 5 - Short Answer (8 pts.)

1. Explain **two** ways that islands are formed in Oceania. (4 pts.)
   A.

   B.

2. Identify **four (4) common** features found among the islands of Oceania. (4 pts.)
   A.

   B.

   C.

   D.

Bonus Questions:

1. What is the difference between earth's geographic and magnetic poles. (2 pts.)

2. Explain how Antarctica, a desert, can have 9/10th of the world's ice? (2 pts.)